6 Fun with Give and Take

0325CH06

Cricket Match

In a cricket match, Sri Lanka made 235 runs.

India has made 123 runs. How many more runs does India need to win?

To win India must make 236 runs.

Runs India needs to win:

236 – 123 = ?

Guess...

To win India needs

(a) more than 100 runs

(b) less than 100 runs

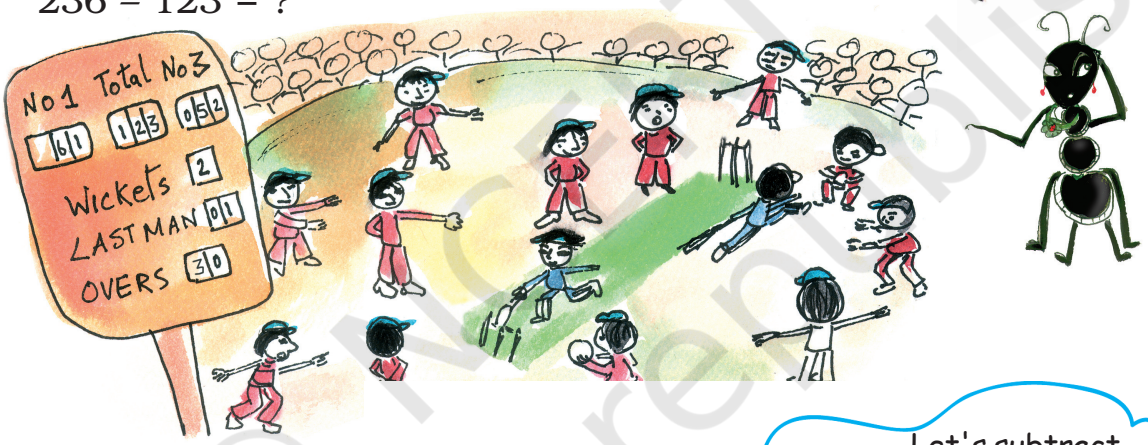

Let's subtract by first taking away 1 s from 1 s

	100	10	1
Runs to win	2	3	6
Runs by India –	1	2	3
Runs needed	1	1	3

100 10 ~~10~~ 1 1 1 ~~1~~ ~~1~~
~~100~~ ~~10~~ ~~1~~

So we are left with

100 10 1 1 1

To win India must make 113 runs

© NCERT not to be republished

Try it Yourself

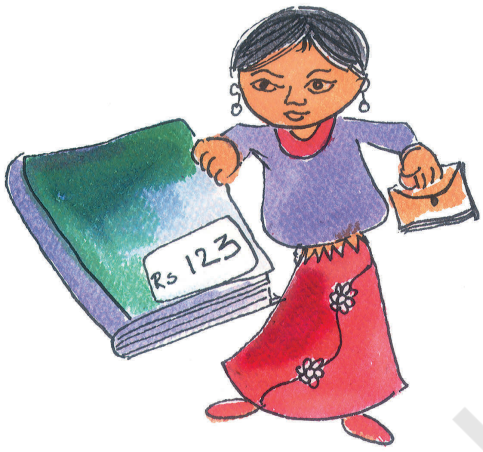

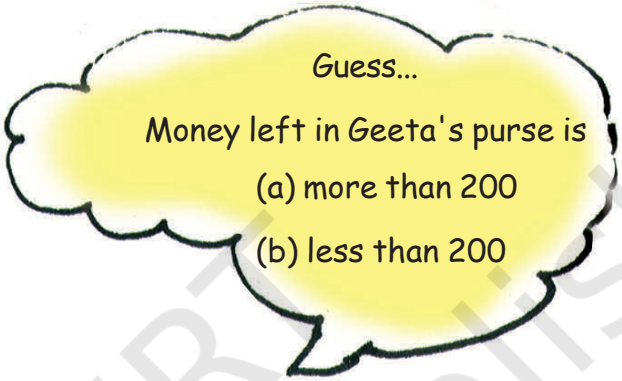

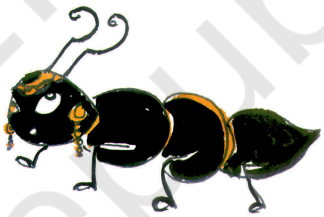

Geeta had Rs 368 in her purse.

She bought a book for Rs 123.

How much money is left in her purse?

Money left in her purse is Rs 368 – Rs 123 = ?

	100	10	1
Money in Geeta's purse	3	6	8
Cost of book –	1	2	3

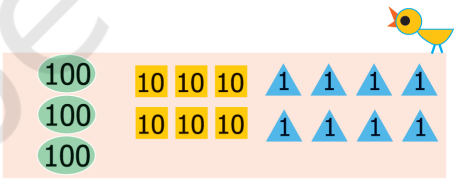

The teacher should discuss with students which number is to be placed above and why.

© NCERT not to be republished

Can You Help Nabeela?

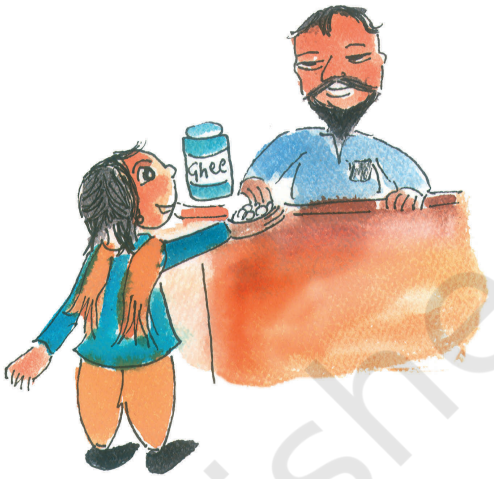

Nabeela's mother sent her to the market to buy some things. She gave her Rs 245. Nabeela bought 1 kg ghee for Rs 127. The shopkeeper gave her back Rs 98.

(Kilogram is written as kg.)

Did the shopkeeper give her the right amount?

Let's find out.

		100	10	1
Money Nabeela had		2	4	5
Cost of Ghee	-	1	2	7

100 100 10 10 10 10 1 1 1 1 1

We cannot take seven 1 s from five 1 s

So borrow 10

10 is 1 1 1 1 1 1 1 1 1 1

Now we have fifteen 1 s

		100	10	1
		2	~~4~~ 3	5 1
	-	1	2	7

100 100 10 ~~10~~ 10 10 1 1 1 1 1 1 1 1 1 1 1 1 1 1 1

© NCERT not to be republished

	100	10	1
	2	~~4~~ (3)	5 (1)
−	1	2	7
			8

100 10 100 10 10

1 1 1 1 1 1 1 1 ~~1~~ ~~1~~ ~~1~~ ~~1~~ ~~1~~ ~~1~~ ~~1~~

From fifteen 1 s take away seven 1 s. Only eight 1 s left.

	100	10	1
	2	~~4~~ (3)	5 (1)
−	1	2	7
		1	8

100 10 100 ~~10~~ ~~10~~

1 1 1 1 1 1 1 1

Now take away 10 s. Only one 10 left.

	100	10	1
	2	~~4~~ (3)	5 (1)
−	1	2	7
	1	1	8

100 ~~100~~ 10

1 1 1 1 1 1 1 1

Now take away 100 s. Only one 100 left.

So tokens left are

100 10 1 1 1 1 1 1 1

The shopkeeper had to give Nabeela Rs 118.

How much more money should the shopkeeper give Nabeela?

© NCERT not to be republished

Practice Time

1.

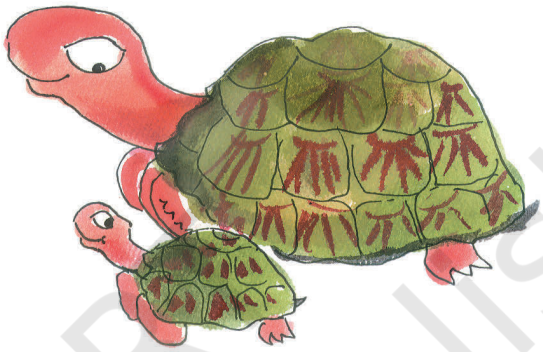

Baby tortoise is 33 years old. Mummy tortoise is 150 years old. How much younger is Baby tortoise than Mummy tortoise?

   Age of Mummy tortoise: 150 years

   Age of Baby tortoise: 33 years

	100	10	1
	1	$^{4}\cancel{5}$	$^{1}0$
–		3	3
	1	1	7

Baby tortoise is 117 years younger than Mummy tortoise.

2.

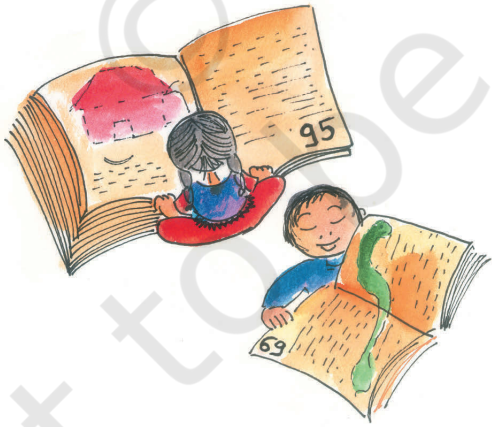

Arvind has read 69 pages of a story book. Gouri has read 95 pages of that story book. Who has read more pages and how many more?

	10	1
	9	5
–	6	9

Teachers should motivate students to decide which operation they have to use to solve a problem. More such exercises can be given where students decide the appropriate operation.

© NCERT not to be republished

3.

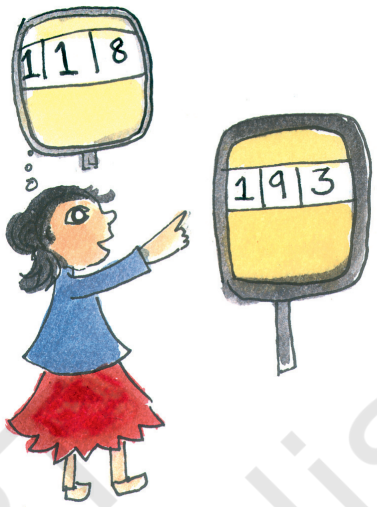

Reena noted the electricity meter readings of her house. Last month's reading was 118 units. This month's reading is 193 units. How much electricity did she use in one month?

This month's reading _____

Last month's reading _____

	100	10	1
	1	9	3
−	1	1	8

She used _____ units of electricity.

4.

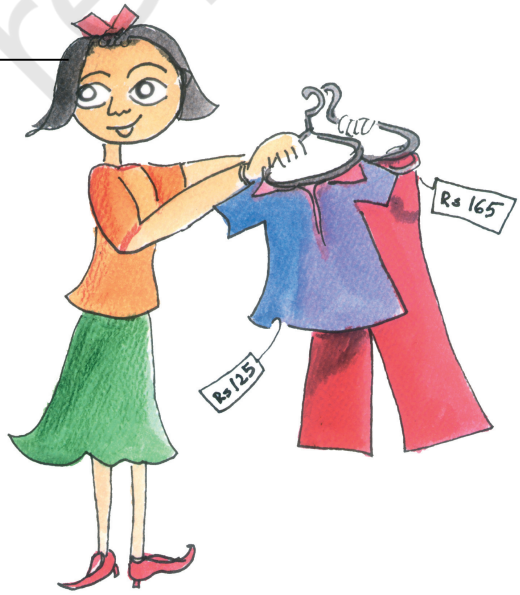

Khushboo bought a shirt for Rs 125 and trousers for Rs 165. How much money did she spend altogether?

Bought a shirt for Rs _____

Bought trousers for Rs _____

	100	10	1
	1	6	5
+	1	2	5

She spent Rs _____ altogether.

© NCERT not to be republished

5.

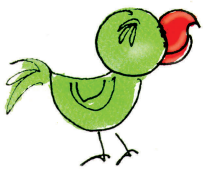

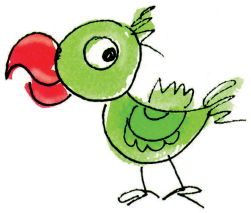

Solve the following:

17	14	39	12	86
− 3	+ 3	− 10	+ 24	− 58

139	237	325	474
− 110	+ 213	− 204	− 136

642	49	135
− 413	+ 20	+ 146

6. Check your answers yourself:

236	122	**340**	312
− 114	+ 114	− 28	+ 28
122	**236**	312	**340**

© NCERT not to be republished

Check Rashi's subtraction using addition. Give her a ✓ for every right answer.

	3	**8**	**4**
–	2	4	3
	1	4	1

	1	4	1
+	2	4	3
	3	**8**	**4**

✓

	4	6	8
–	1	3	9
	2	2	1

+			

	3	5	6
–	2	4	7
	1	1	9

+			

	4	6	8
–	1	3	9
	2	2	1

+			

7.

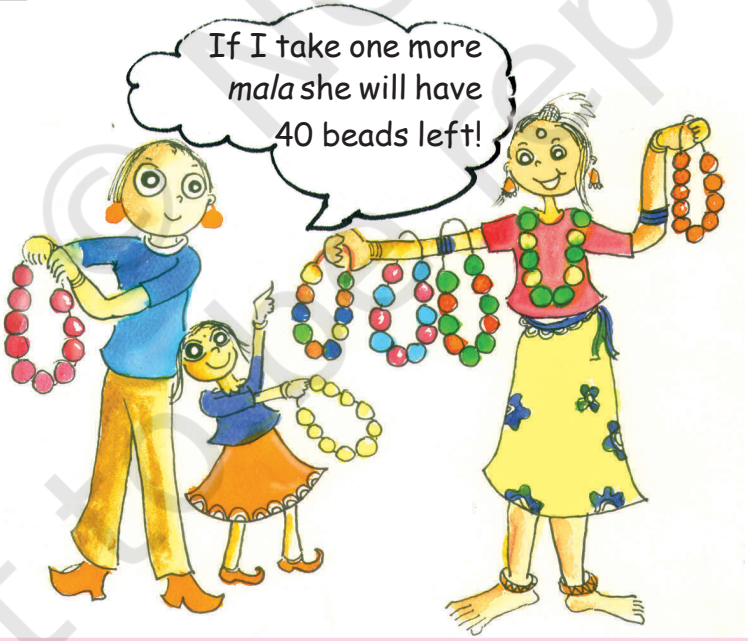

Fill in the missing numbers in the coloured boxes.

	7	8
–	3	
		5

	2	1	
–	1		7
		3	2

		6
–	3	
	6	0

		4	4
–	2	3	8
	2		

The teacher should encourage students to discuss and correct the wrong answers. Children love to correct others' mistakes (for a change!) and also learn from this process.

© NCERT not to be republished

Let's Deliver Letters

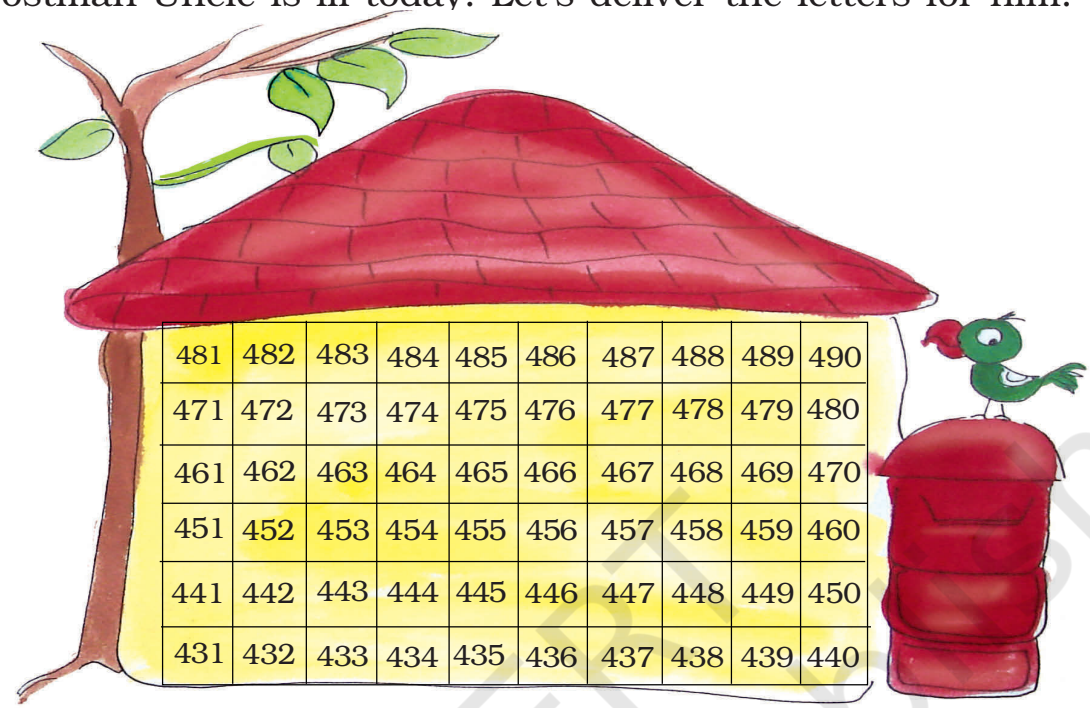

Postman Uncle is ill today. Let's deliver the letters for him.

481	482	483	484	485	486	487	488	489	490
471	472	473	474	475	476	477	478	479	480
461	462	463	464	465	466	467	468	469	470
451	452	453	454	455	456	457	458	459	460
441	442	443	444	445	446	447	448	449	450
431	432	433	434	435	436	437	438	439	440

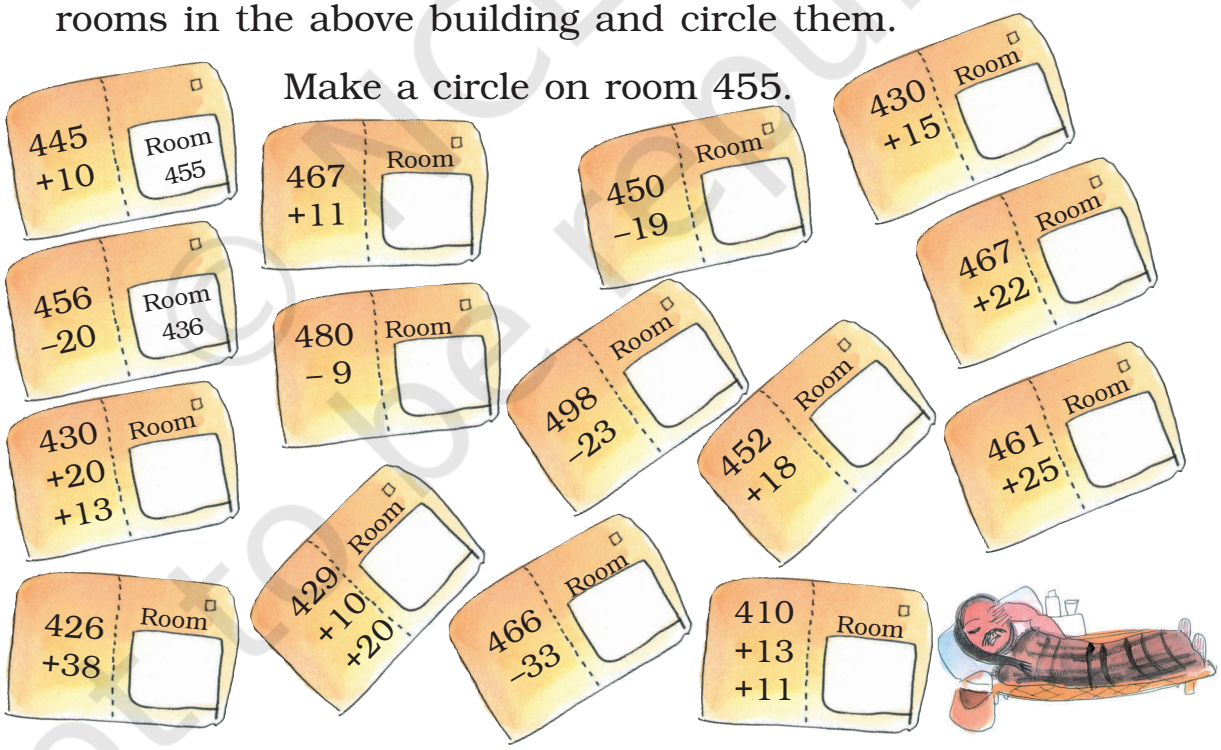

Write the correct room numbers on the letters. Then find the rooms in the above building and circle them.

Make a circle on room 455.

The teacher should encourage students to solve the problems mentally using the above chart.

© NCERT not to be republished

Find the Missing Numbers

Look at the number patterns. Write the missing numbers.

a) 100, 200, 300, _____, _____, 600, _____

b)

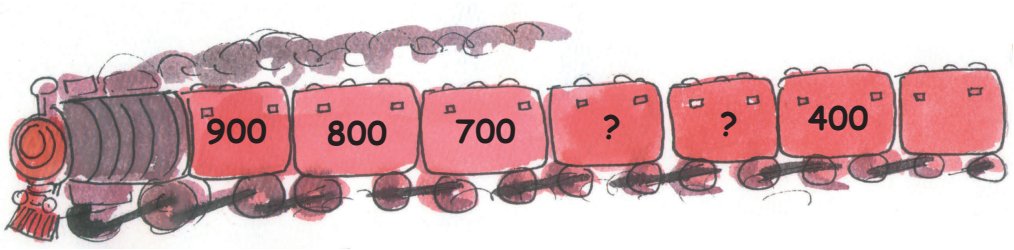

c) 50, 100, 150, 200, _____, _____, _____, _____

d)

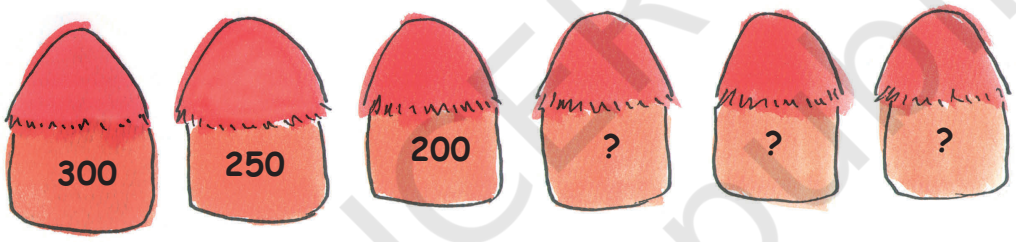

e)

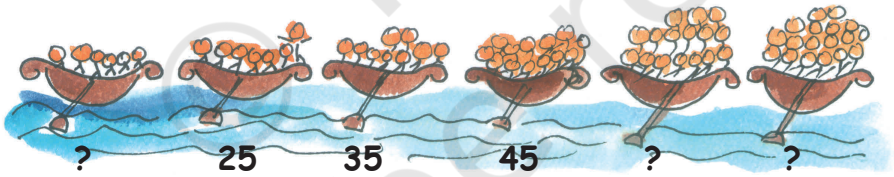

f) 280, 260, 240, _____, _____, _____, _____

g) 125, 150, 175, 200, _____, 250, _____, _____

© NCERT not to be republished

Mental Maths

A.

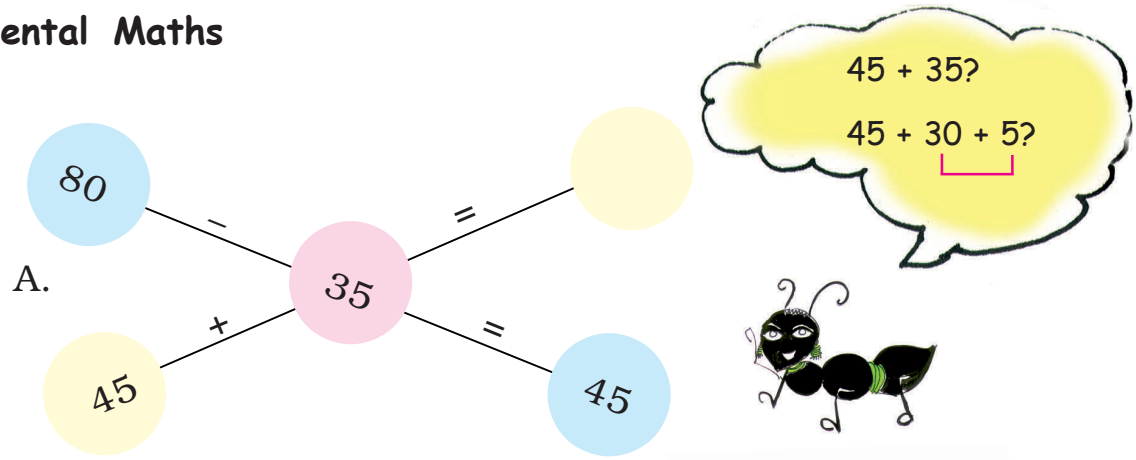

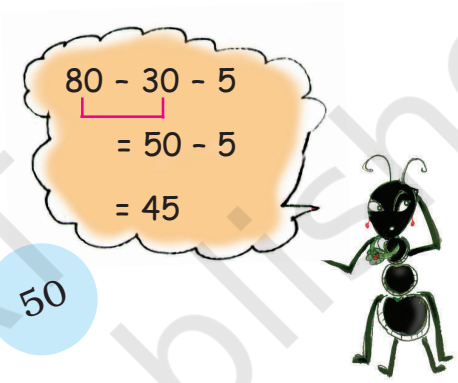

B.

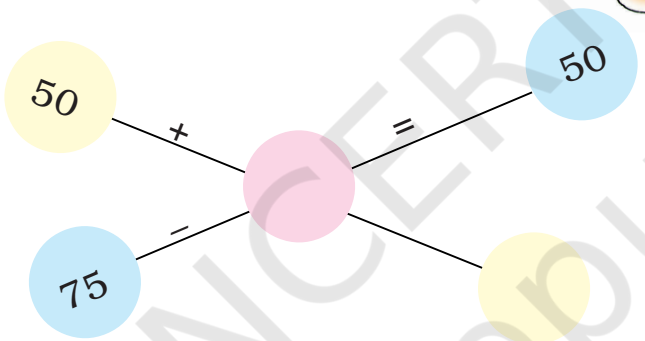

C.

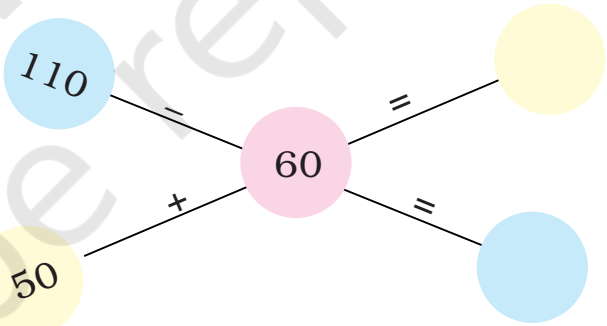

D.

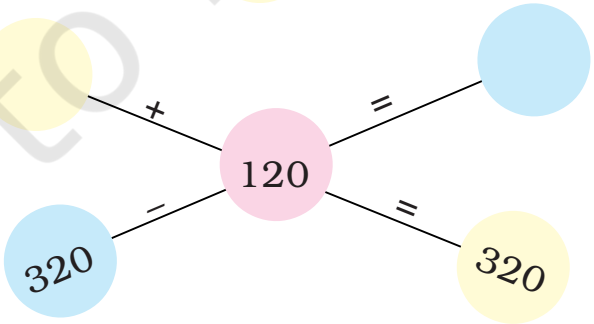

© NCERT not to be republished

Practice Time

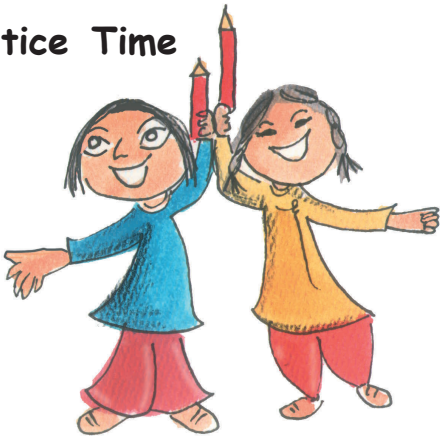

1.

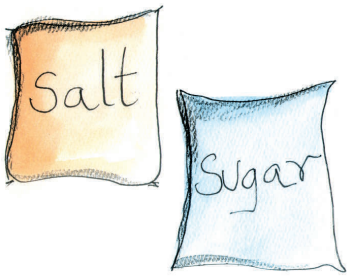

Indu's pencil is 15 cm long.
   Jyoti's pencil is 8 cm long.
   Whose pencil is longer?
   How much longer?

2. Ask your Papa or Mummy
   Price of 1 kilogram salt –
   Price of 1 kilogram sugar –
   Which one is more costly?
   How much more does it cost?

3.

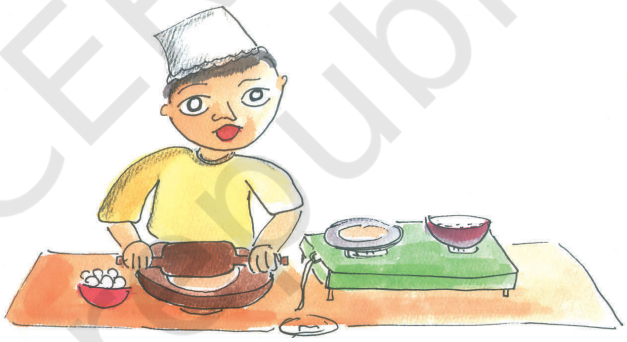

Ajay cooked *chapatis* in 25 minutes. Then he made *daal* in 15 minutes. How much time did he take to cook both things?

4. Chanchal sells school sweaters. In 2 days she sold some red, blue and grey coloured sweaters.

	Red	*Blue*	*Grey*
Sweaters sold on first day	38	66	74
Sweaters sold on second day	40	23	89

Look at the above and answer the following:

(a) How many grey sweaters did Chanchal sell in 2 days?

(b) Did she sell more red sweaters than blue sweaters in 2 days?

© NCERT not to be republished

(c) How many red and grey sweaters did she sell on the first day — more than 120 or less than 120? Tick (✓) the right answer.

more than 120 ☐ less than 120 ☐

(d) How many sweaters in all did she sell on the second day — more than 140 or less than 140? Tick (✓) the right answer.

more than 140 ☐ less than 140 ☐

5.

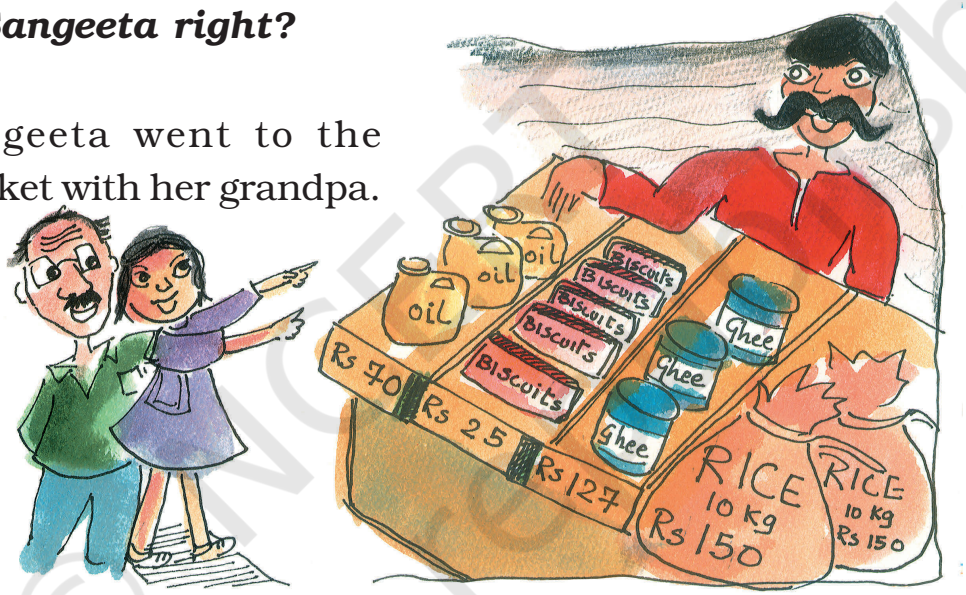

Is Sangeeta right?

Sangeeta went to the market with her grandpa.

She looked at the prices and said to her grandpa —

(a) Ghee is Rs 102 rupees costlier than biscuits. ☐

(b) Price of oil and ghee altogether is more than Rs 200. ☐

(c) Price of ghee and 10 kg rice is less than Rs 300. ☐

(d) Oil costs Rs 40 more than a pack of biscuits. ☐

Is Sangeeta right? Mark (✓) or (×) in the box.

Can you find this without using paper and pencil?

© NCERT not to be republished

Story Problems

Nisha and Sonu were making story problems. Nisha said — 13 boys and 14 girls in a class. Sonu, can you make a problem on it?

Sonu wrote	There are 13 boys and 14 girls in a class.
	How many students are there altogether?

You can also make story problems with your friends. Look at each picture and the words next to it. Write your problem below it.

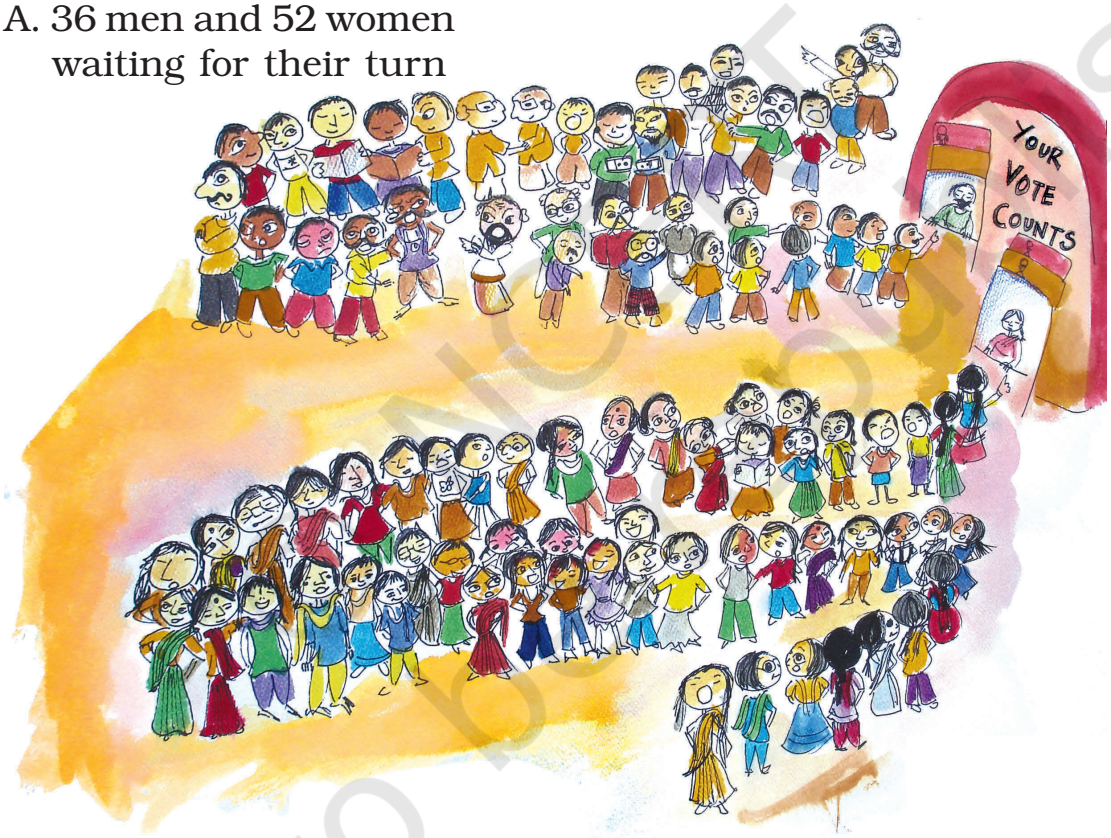

A. 36 men and 52 women
waiting for their turn

not to be republished

B. We have our mid-day meal in 20 minutes and play for 15 minutes.

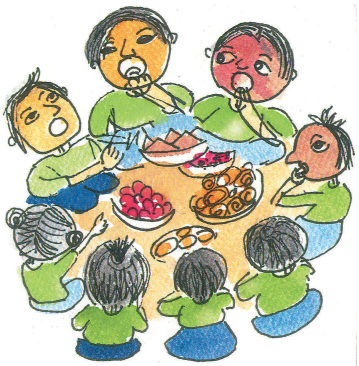

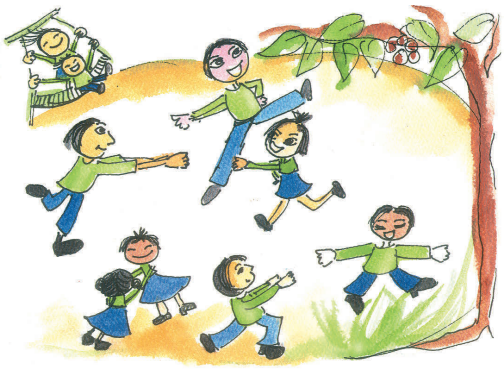

C. The post office is 1 kilometre from Shahid's home and 2 kilometres from his school.

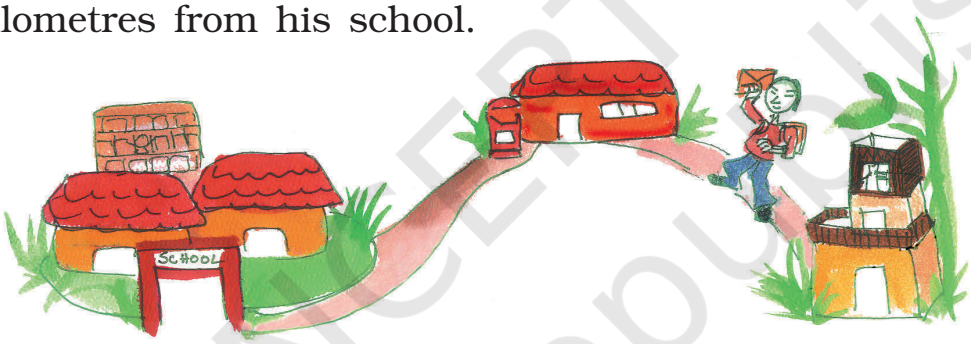

D. Bunty has read 27 books and Babli has read 34 books.

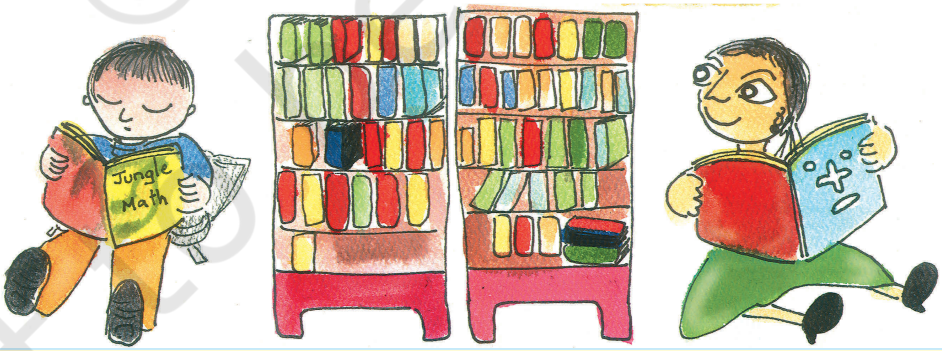

© NCERT not to be republished

Count to Subtract!

Dolma bought 4 dozen (48) bananas and gave one to each of her friends. 13 bananas were left. How many friends got a banana?

As you know, this can be found by counting forward from 13. It is easier to count in jumps of 10. You can also use Kittu's home shown on page 29 to solve these problems.

48 – 13

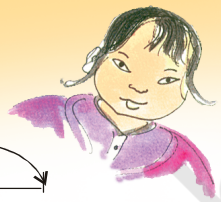

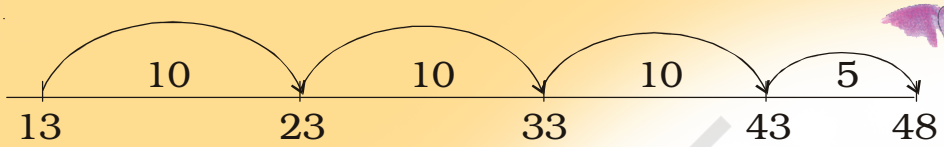

10 + 10 + 10 + 5 = 35

So 48 – 13 = 35

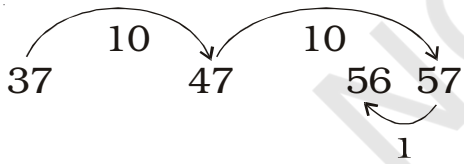

A. 56 – 37 = ?

10 + 10 – 1 = _____

So 56 – 37 = ☐

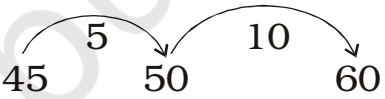

B. 60 – 45 = ?

5 + 10 = _____

So 60 – 45 = ☐

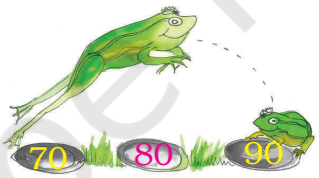

C. 80 – 59

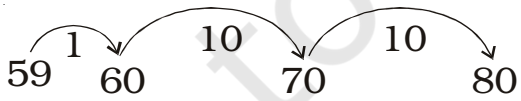

_____ + _____ + _____ = ☐

So 80 – 59 = ☐

D. 85 – 63 = ☐

E. 84 – 69 = ☐

F. 60 – 20 = ☐

G. 90 – 50 = ☐

© NCERT not to be republished

All the King's Horses....

Once there was a king who could count only up to 9. Up to what number can you count?

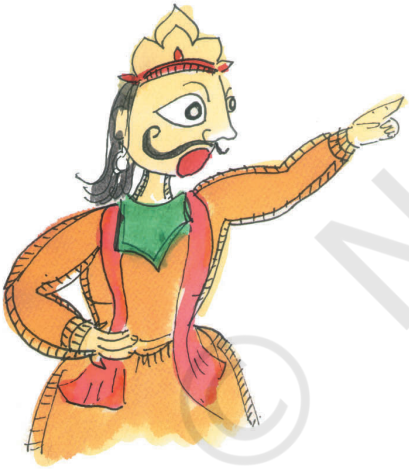

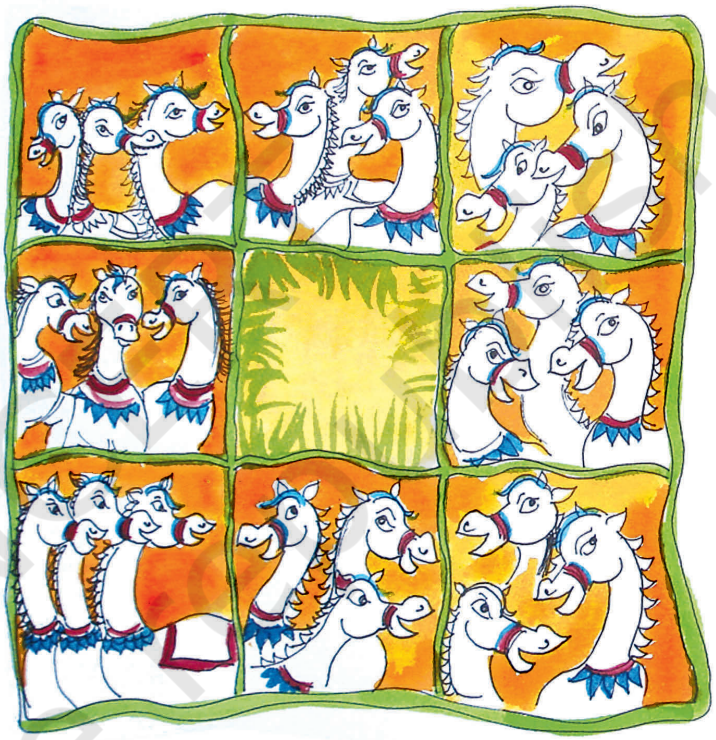

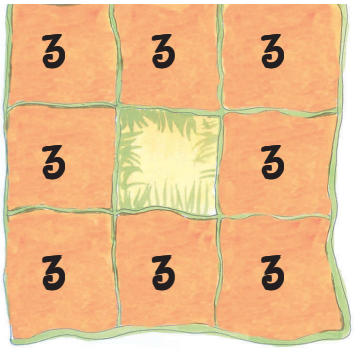

The king loved horses. But he could never count all of them. He kept them in such a way that he needed to count only up to 9 from each side.

How many horses in all did the king have? _____

© NCERT not to be republished

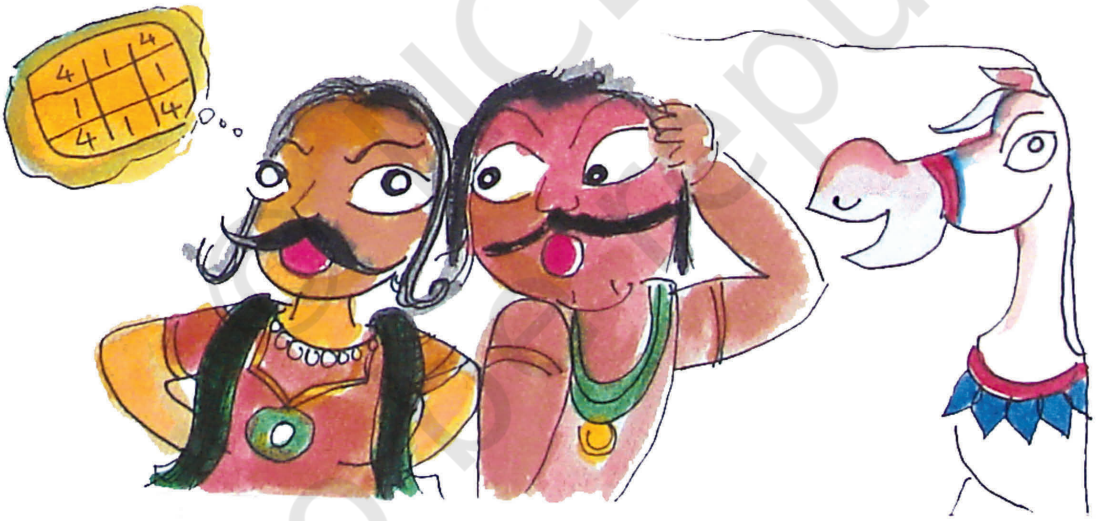

One day a visitor with 4 horses came there. It was getting dark so he wanted to stay there at night. But the horse-keeper was scared. If the king saw these extra horses he would be very angry! The visitor said — do not worry. The king will never know. So he arranged the horses like this:

2	5	2
5		5
2	5	2

How many horses are there now? _____

At night the king came to count the horses. Along each side he counted 9 horses. Ah! That's fine – he said. Then he happily went to sleep.

2021-22

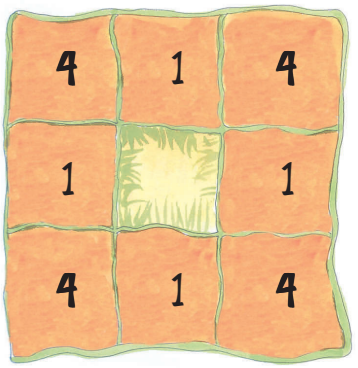

In the morning the clever visitor tried another trick. He took out his own 4 horses. But he also ran away with some of the king's horses. He left the king's horses standing in this way.

The silly king did not find any horse missing. Can you help him?

How many horses are now left? _____

How many of the king's horses were taken away?

(Based on a Tamil folk story from the book "Numeracy Counts!")

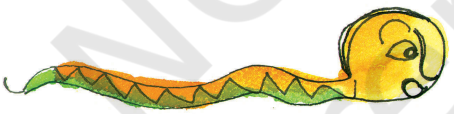

PuZZle

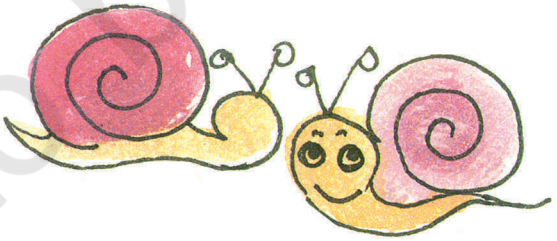

What numbers are we?

If you add us both you get 100.

The difference between us is also 100.

© NCERT not to be republished